Grade 5 Day 5

Snow packet for Ms. Z's Science/Social Studies Class

Name: _____

Date:_____

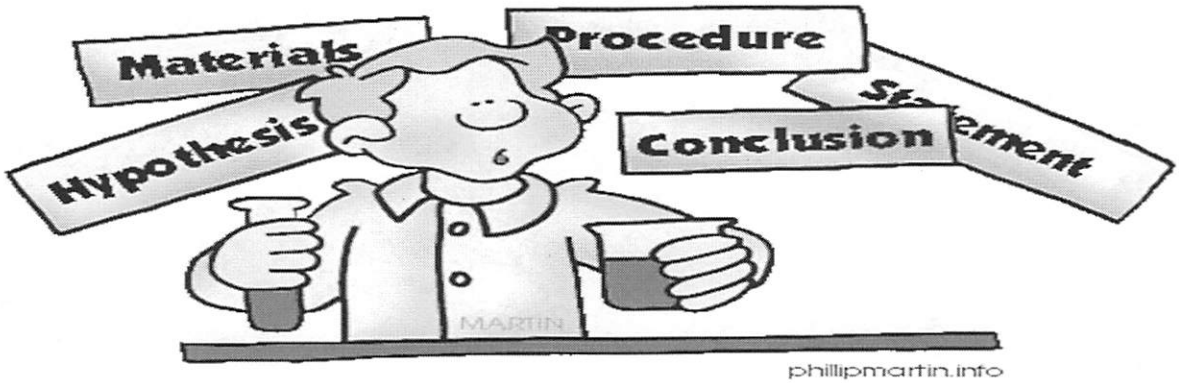


Entire packet must be turned in 2 days after a Non-Traditional Instructional Day!!!!!!!

Please do not separate packet or pages.

Please contact me on LiveGrades should you have any questions about your class material.

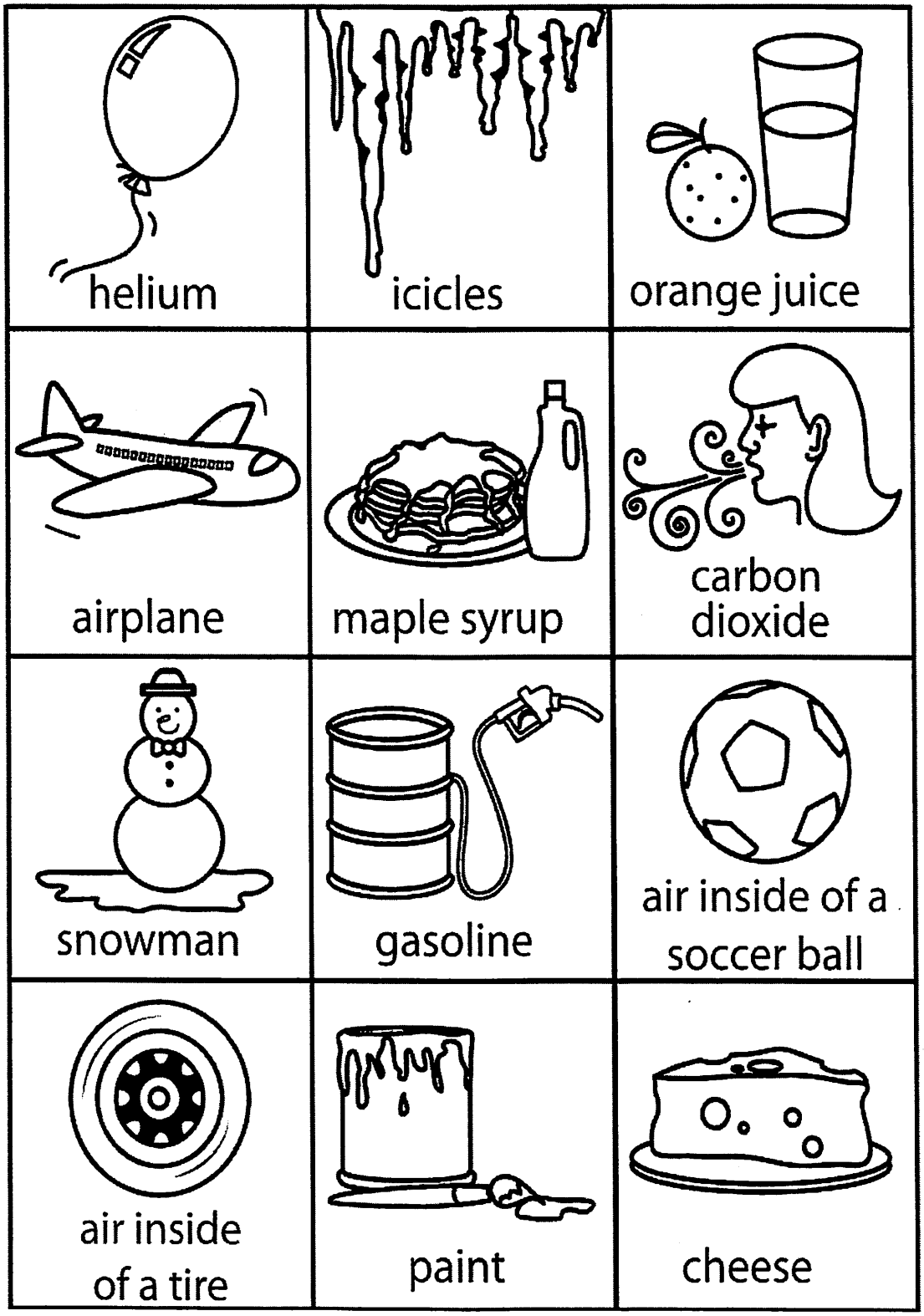
helium
icicles
orange juice
airplane
maple syrup
carbon dioxide
snowman
gasoline
air inside of a soccer ball
air inside of a tire
paint
cheese

| solid | liquid | gas |
| --- | --- | --- |
| | | |
| | | |
| | | |
| | | |

Name: _____

# Name the Moon Phase

## Moon Phases

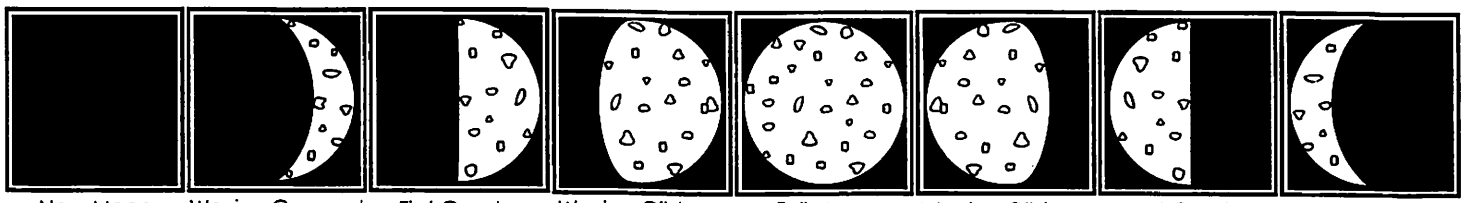

New Moon | Waxing Crescent | First Quarter | Waxing Gibbous | Full Moon | Waning Gibbous | Last Quarter | Waning Crescent

Fill in the correct Moon phase for each picture below.

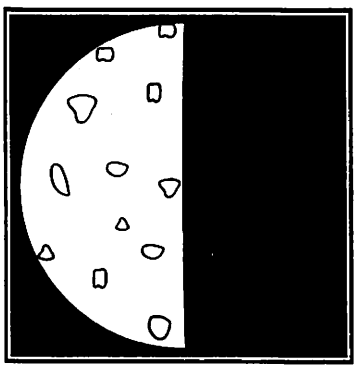

_____

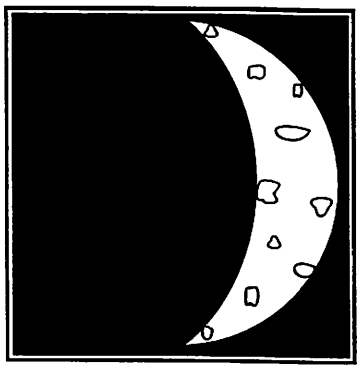

_____

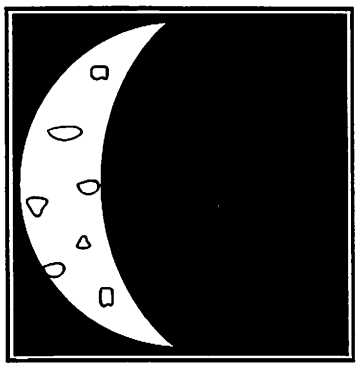

_____

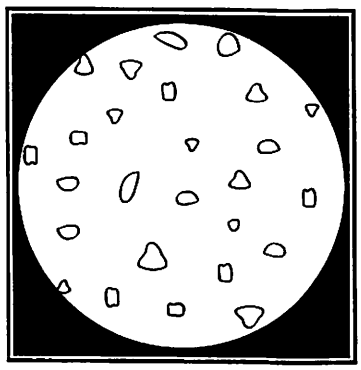

_____

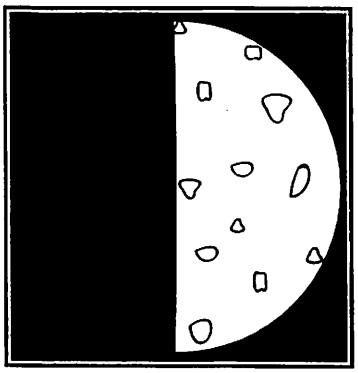

_____

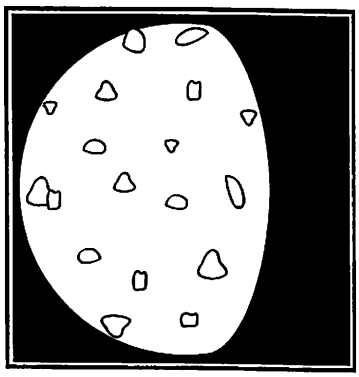

_____

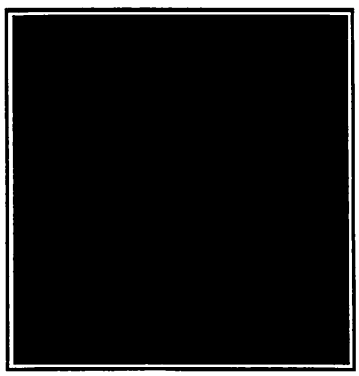

_____

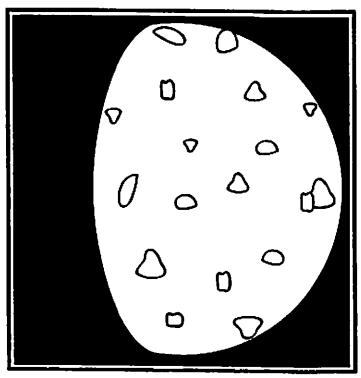

_____

Name: _____

# Compass Points

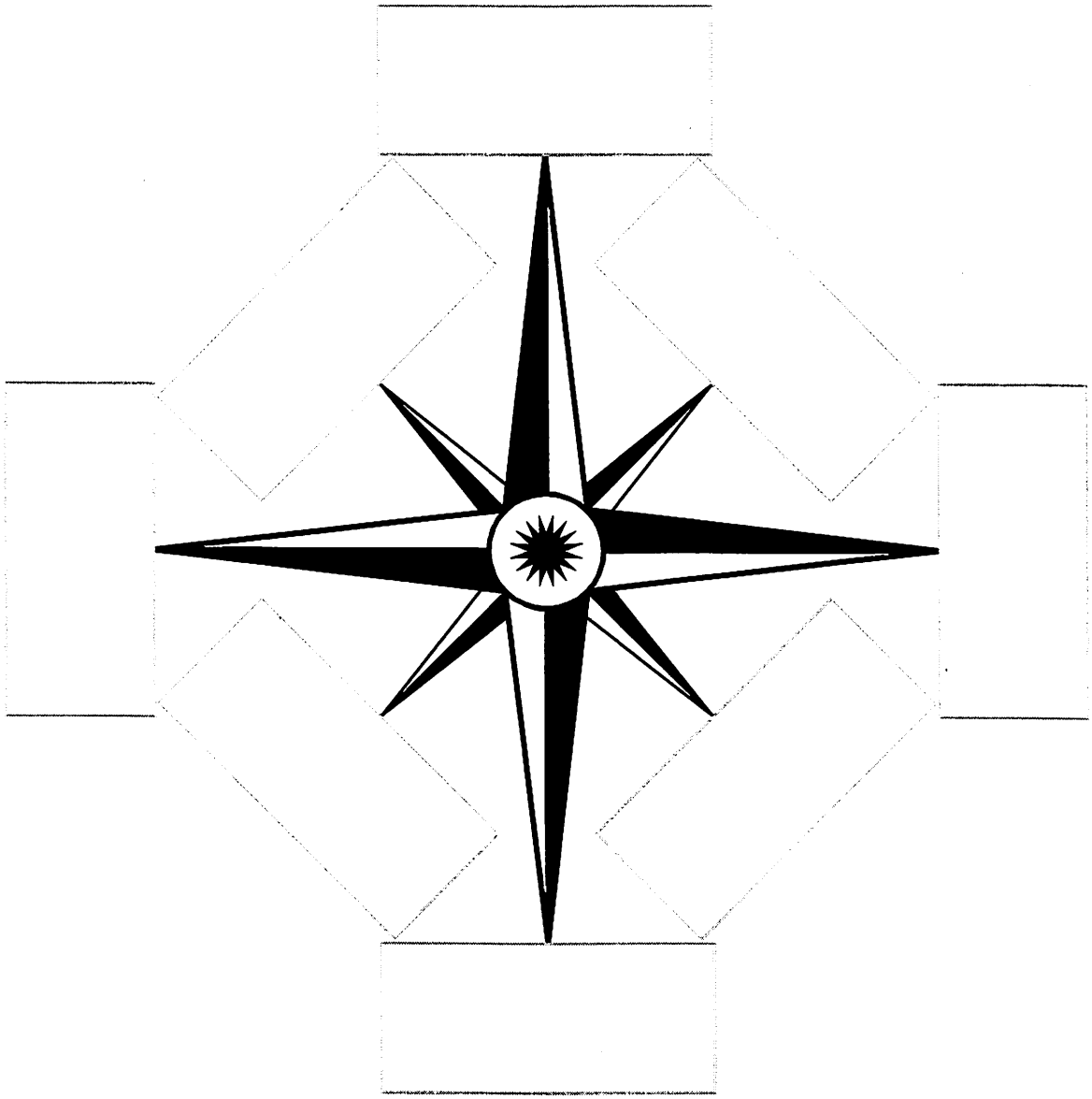

Cut out the direction names and glue them onto the compass rose.

Super Teacher Worksheets - *www.superteacherworksheets.com*

| | | | |
|---|---|---|---|
| NORTH | SOUTH WEST | EAST | WEST |
| SOUTH EAST | NORTH WEST | SOUTH | NORTH EAST |

Name: _____

# Reading a Map

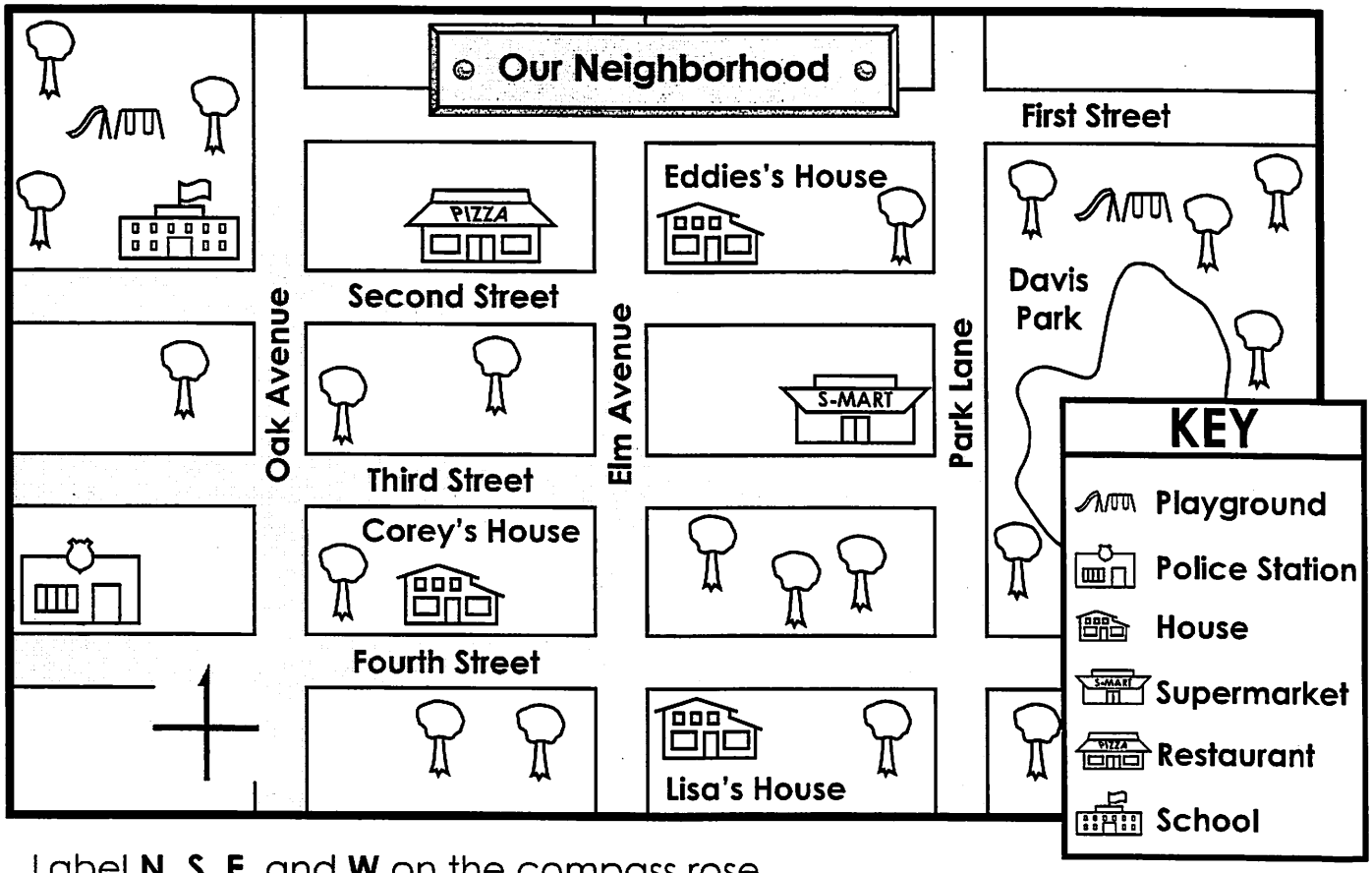


1. Label **N**, **S**, **E**, and **W** on the compass rose.

Write **north**, **south**, **east**, or **west** to complete each sentence.

2. To go from Eddie's house to the school, you travel _____.

3. The supermarket is _____ of Lisa's house.

4. A police officer would go _____ to Davis Park.

5. Students walk _____ to the school after using the school playground.

6. Corey goes _____ to eat at the restaurant.

7. Eddie would walk _____ to use the Davis Park playground.

8. Eddie would walk _____ to visit Lisa.